1ねんせい

さくらんぼけいさん ひきざん ステップ３（6）

ねん　　くみ　なまえ

(1) 18-9=

(2) 14-7=

(3) 11-9=

(4) 13-4=

(5) 12-8=

(6) 15-9=

(7) 17-8=

(8) 11-7=

(9) 16-8=

(10) 12-7=

(11) 15-9=

(12) 14-9=

(13) 13-9=

(14) 17-9=

(15) 12-5=

(16) 11-8=